Name _____ Date _____

Chapter 5 Test

Geometry and Fractions

CREATES AND DESCRIBES SHAPES
I can name solid figures.

1.

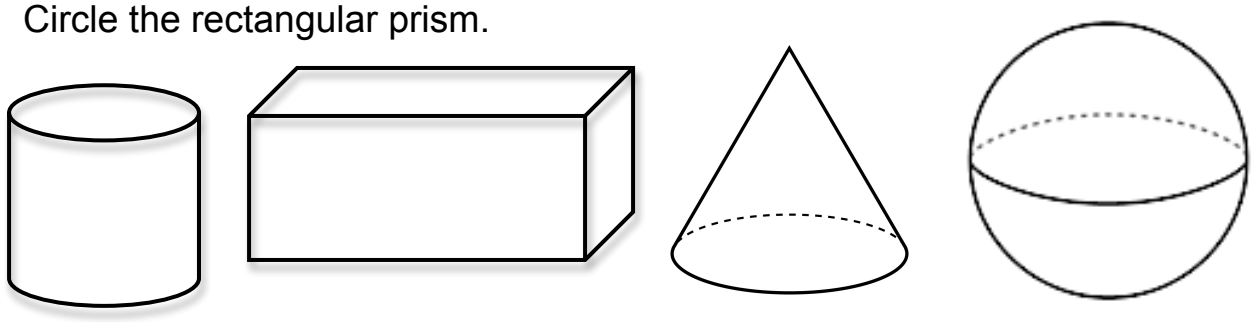

Circle the rectangular prism.

2.

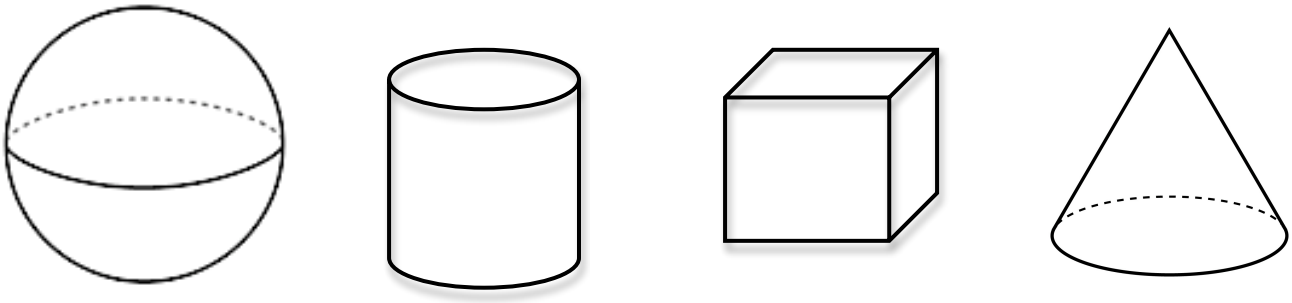

Circle the cone.

3.

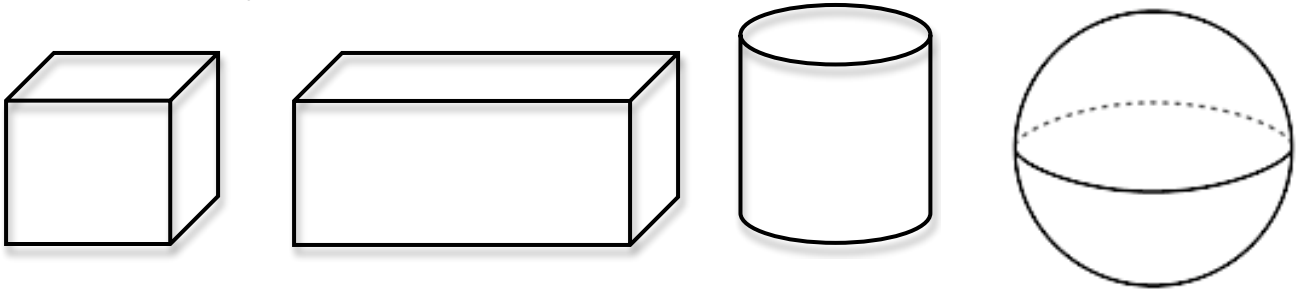

Circle the cylinder.

4.

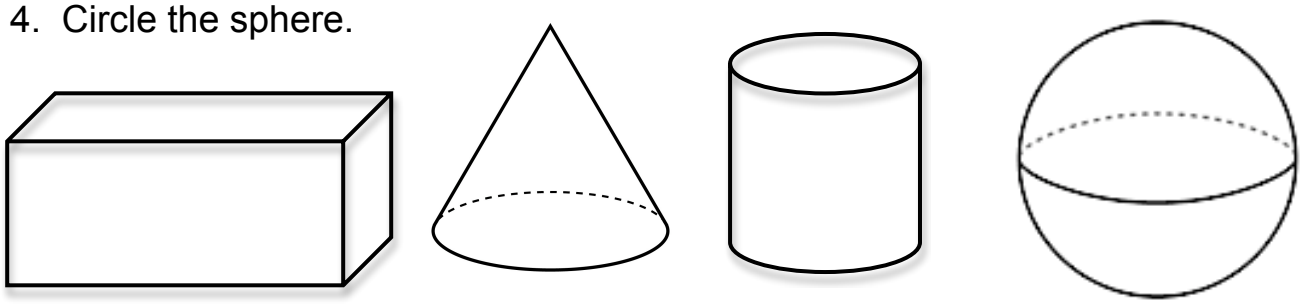

Circle the sphere.

5.

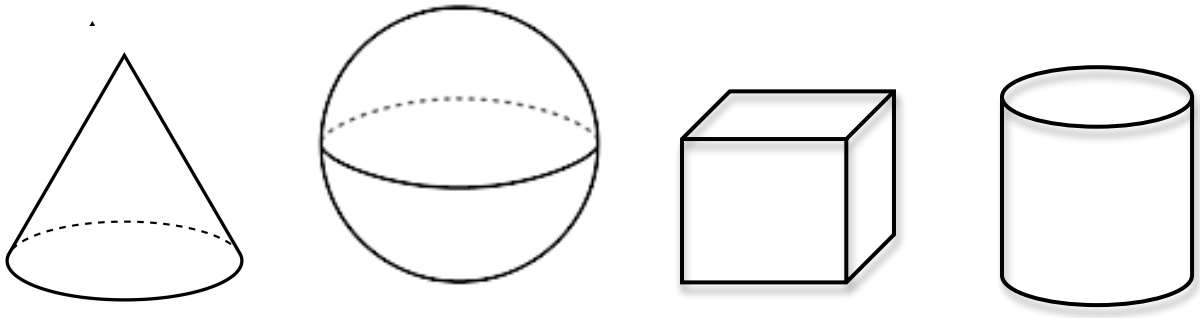

Circle the cube.

I can match a solid shape to its traced shape.

6.

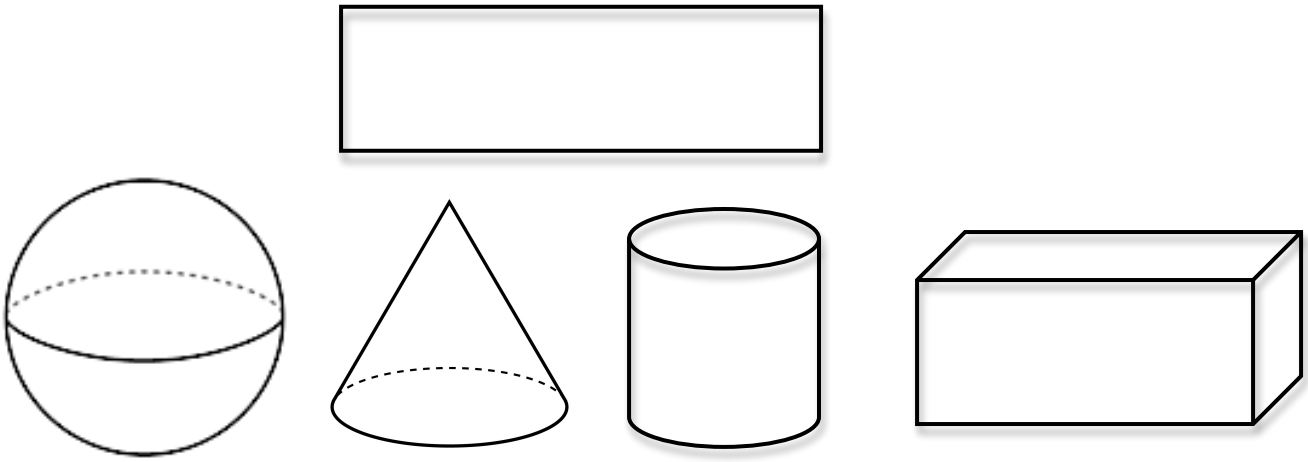

Which solid figure could you trace to make a rectangle?

7.

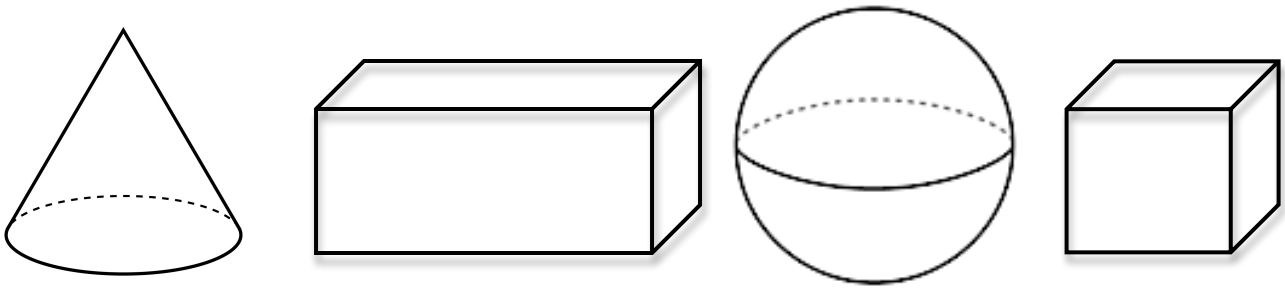

Which solid figure can you trace to make a circle?

I can name and identify plane shapes.

5.

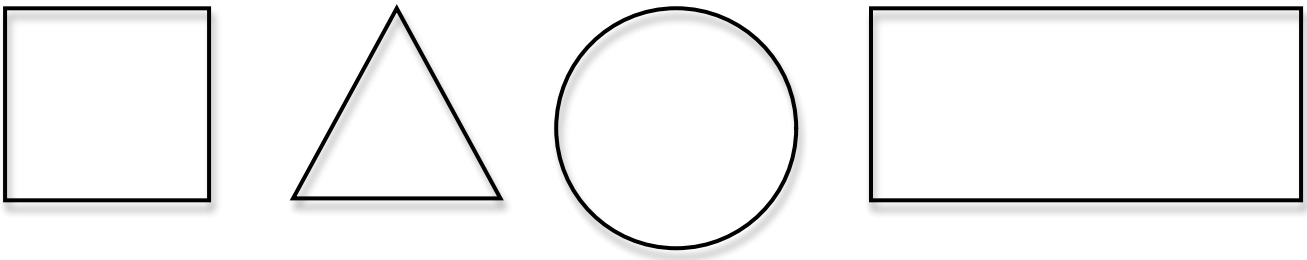

Find the triangle.

6.

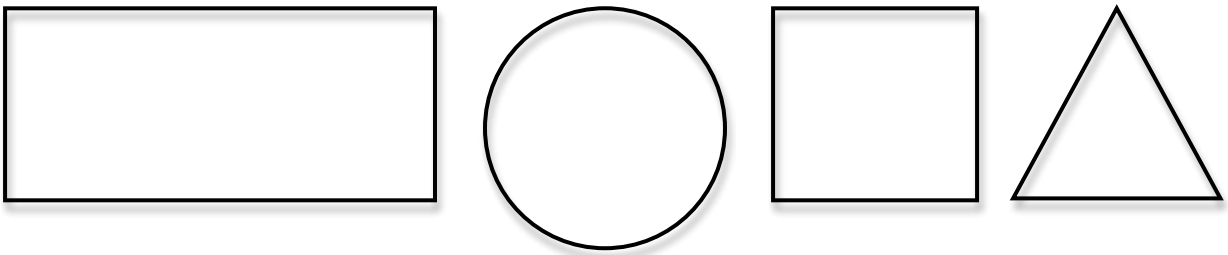

Find the rectangle.

7.

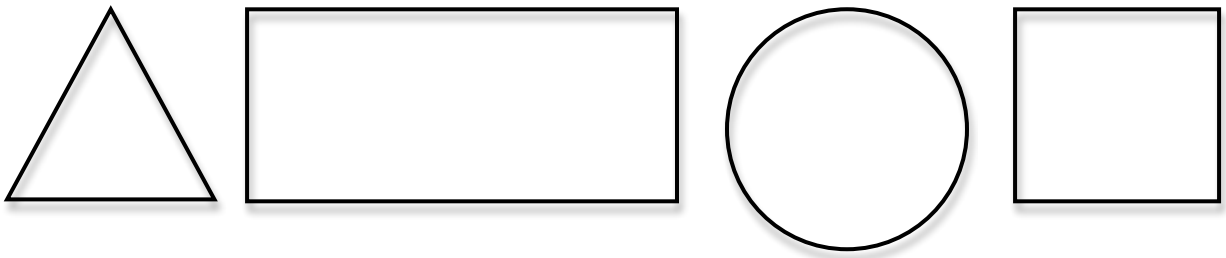

Find the square.

8.

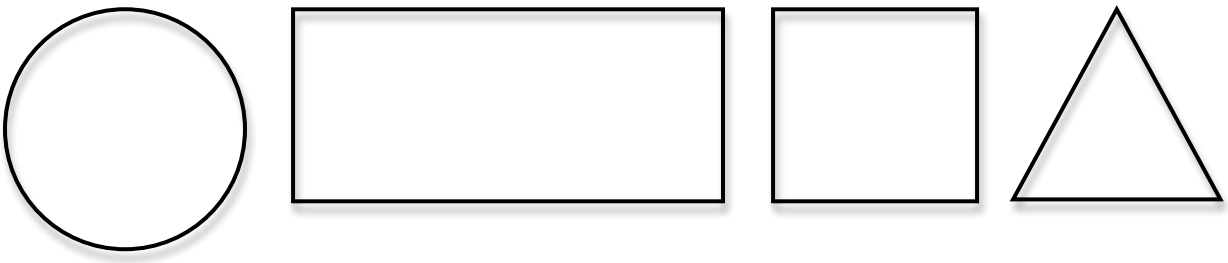

Find the circle.

9.

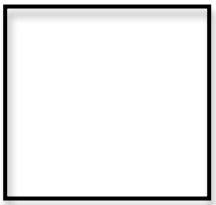

Circle the correct name for each shape.

square
triangle
circle

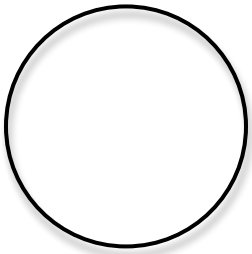

rectangle
square
circle

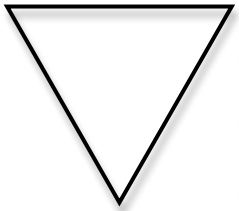

rectangle
triangle
circle

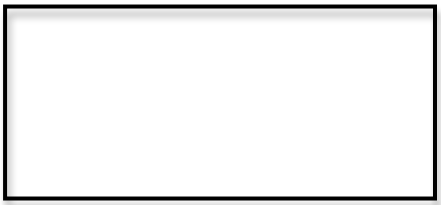

triangle
circle
rectangle

I can sort plane shapes.

Read each clue. Find the shape that matches the clue.

10. I have 3 straight sides and 3 vertices.

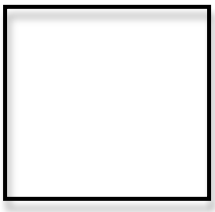
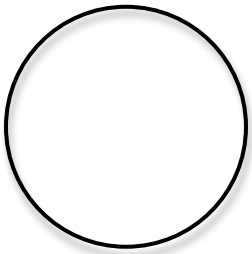
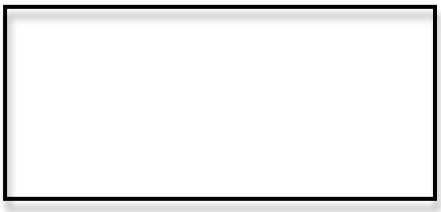
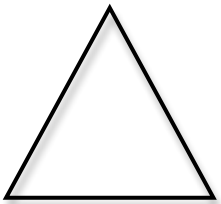

11. I have 4 equal sides and 4 vertices.

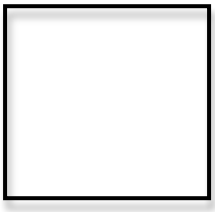
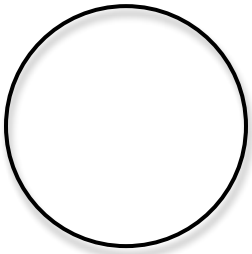
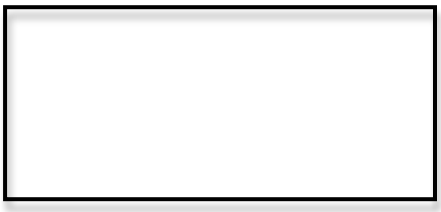
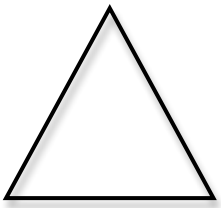

12. I have no sides. I have no vertices.

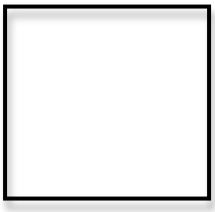
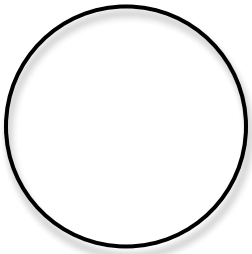
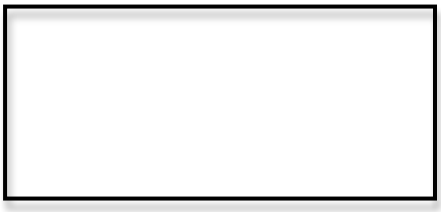
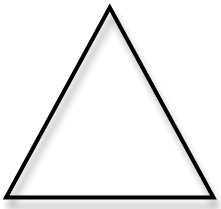